Worksheet 5

I. Colour the level of water in the container based on the given statement:

Half of water in the container	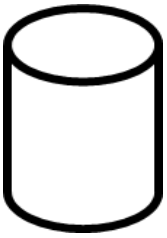
Full of water in the container	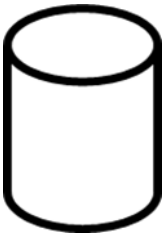
Container A contains more water than container B	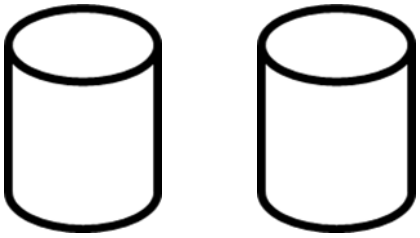 A B
Container A contains less water than container B	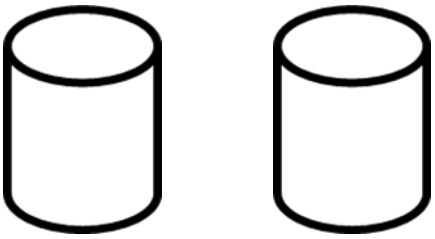 A B
Bowl A can Holds _____ water But Bowl B holds _____water. 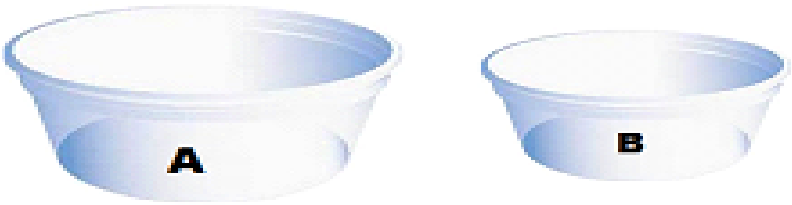	